MATH-in-a-Flash

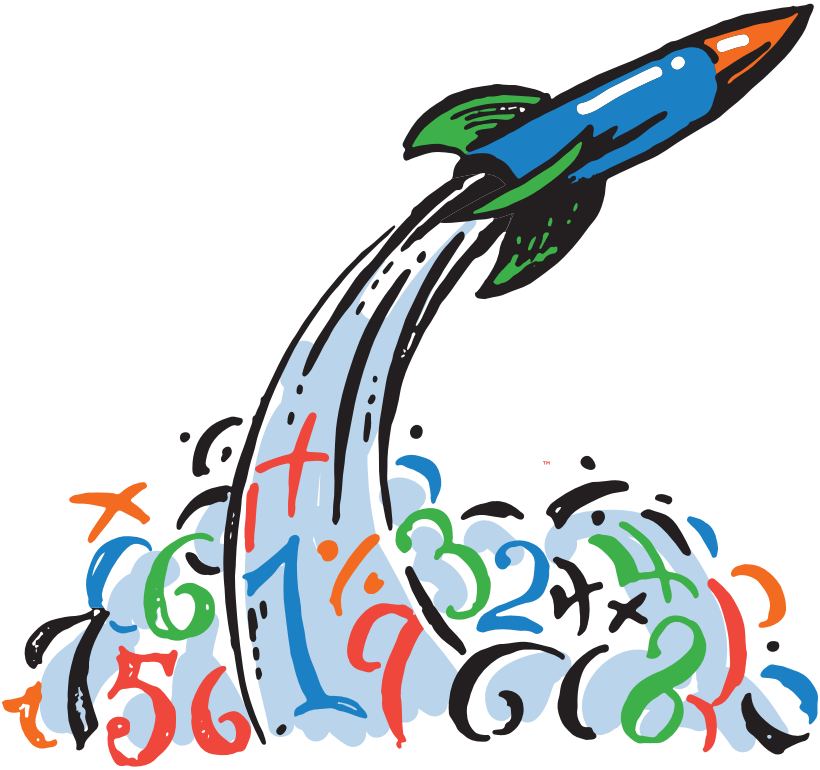

United Way Greater Houston

MATH

In Partnership with ConocoPhillips

A workbook full of amazing math problems and brain teasers that you can do in a flash.

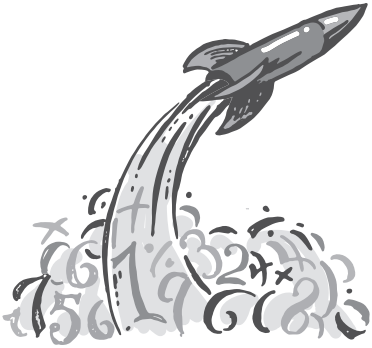

United Way Greater Houston MATH

In Partnership with ConocoPhillips

Welcome students!

This book is designed for you to try your hand at some cool math problems and brain teasers that you can do in a flash! Each day of the week you will solve a fun problem.

How it works:

- There is one problem per page with space for you to show your work.
- Take your time and read all problems carefully.
- If you are stuck, look in the back for the Resource Page.
- Remember, if you are in doubt, draw it!

We hope you enjoy *Math-in-a-Flash*. If you have any questions please ask an adult. We can't wait to see how fast your confidence builds each day as you work through the *math... in a flash*!

Week One

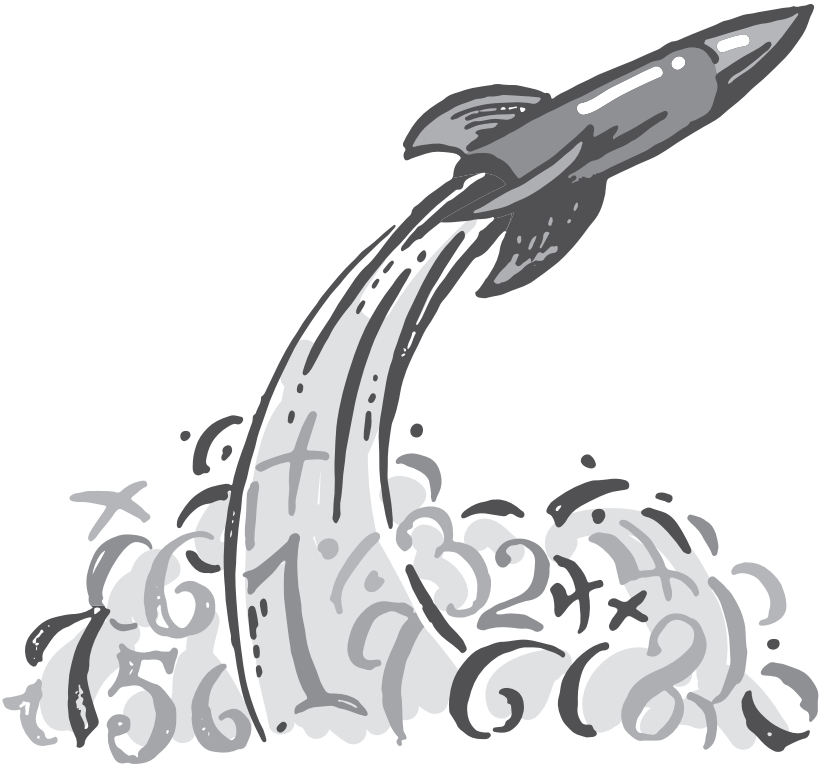

United Way Greater Houston

MATH

In Partnership with ConocoPhillips

MATH-in-a-Flash

Each week Vanessa gets an allowance of ten dollars. She donates two dollars to United Way and buys snack for three dollars. How much money does she have remaining?

MATH-in-a-Flash

Natalie went to the mall yesterday with some friends and purchased a shirt for ten dollars. If she wants to buy now and pay later would she pay with a credit card or a money order?

MATH-in-a-Flash

Jane buys an apple for $0.75 and pays with a $5.00 bill. How much change will she get?

MATH-in-a-Flash

Solve

8	-	2	+	1	=	
-		+		-		+
2	+	9	-	1	=	
+		-		+		+
8	-	8	+	10	=	
=		=		=		=
	+		+		=	

MATH-in-a-Flash

Challenge: So you think you can Math?

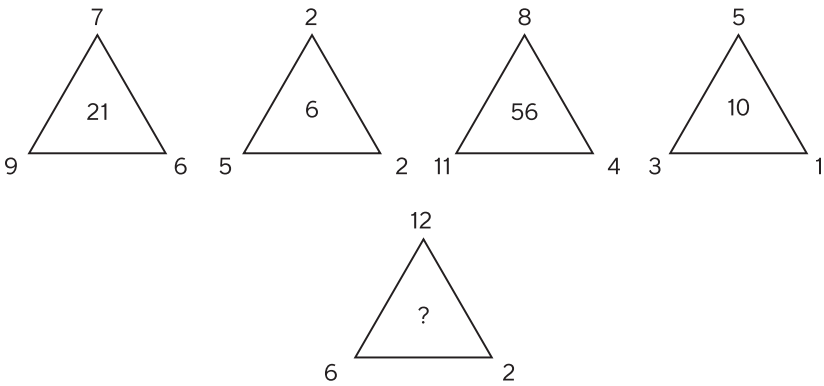

The numbers in the center of the pyramid are related to the numbers at each corner. What is the missing number in the middle of the last pyramid?

Week Two

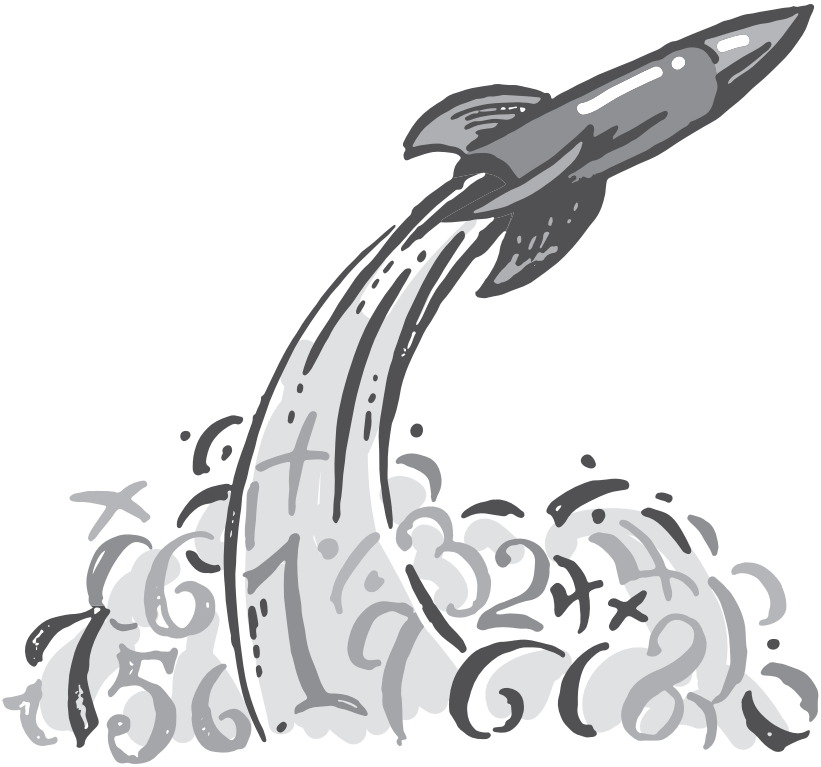

United Way Greater Houston

MATH

In Partnership with ConocoPhillips

MATH-in-a-Flash

Amy ordered 7 pizzas. She paid $315.28. What is the cost of each pizza? *Remember to show your work*.

MATH-in-a-Flash

Randy's team purchased 17 shares of Nike (NKE) for $57.50 per share. How much did they pay for their stock?

MATH-in-a-Flash

If Sloane earns $211.01 after deductions of $40.19, what was her gross income?

MATH-in-a-Flash

Abby gets paid $5 dollars each day that she babysits. She works four days a week. How much does she make in a **month?** *(assume there are 4 weeks in a month) Remember to show your work.*

MATH-in-a-Flash

Challenge: So you think you can Math?

Find the secret trail. Start from the circled number in the box. Using the operation provided at the bottom of the box, add the numbers to create a trail to the end of the circled number.

START

10	7	4	8
1	1	10	10
10	3	10	5
3	7	3	10
		+	57

END

Week Three

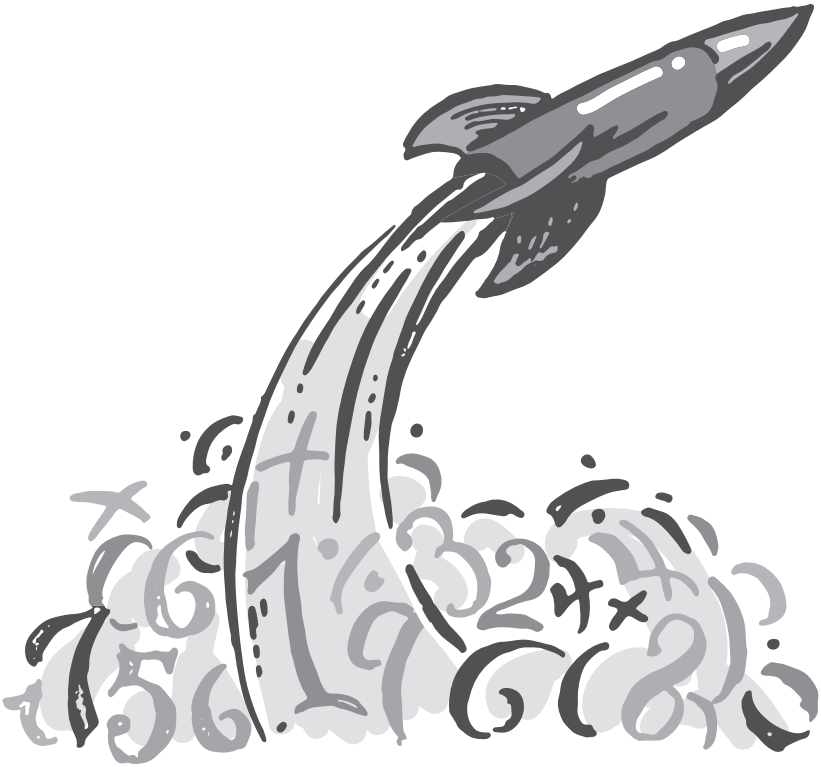

United Way Greater Houston

MATH

In Partnership with ConocoPhillips

MATH-in-a-Flash

Cindy has been saving $30 per month for 9 months to purchase a new iPad. Walmart has a sale on IPads for $300. Did she have enough to purchase the IPad?

MATH-in-a-Flash

A rectangular field measures 10 ft. by 3 ft. What is the area of this field?

MATH-in-a-Flash

You counted 60 eyes in the classroom. How many people are in your class?

MATH-in-a-Flash

Melissa is preparing for a hot dog eating contest. Each day for the first week she ate 14 hot dogs. The next week she increased the number of hot dogs she ate each day by 3. How many hot dogs did Melissa eat in total over the 2-week period? *Remember to show your work.*

MATH-in-a-Flash

Challenge: So you think you can Math?

What's the missing number? *Remember to show your work.*

5, 25, 125, _____, 3,125, 15,625

Week Four

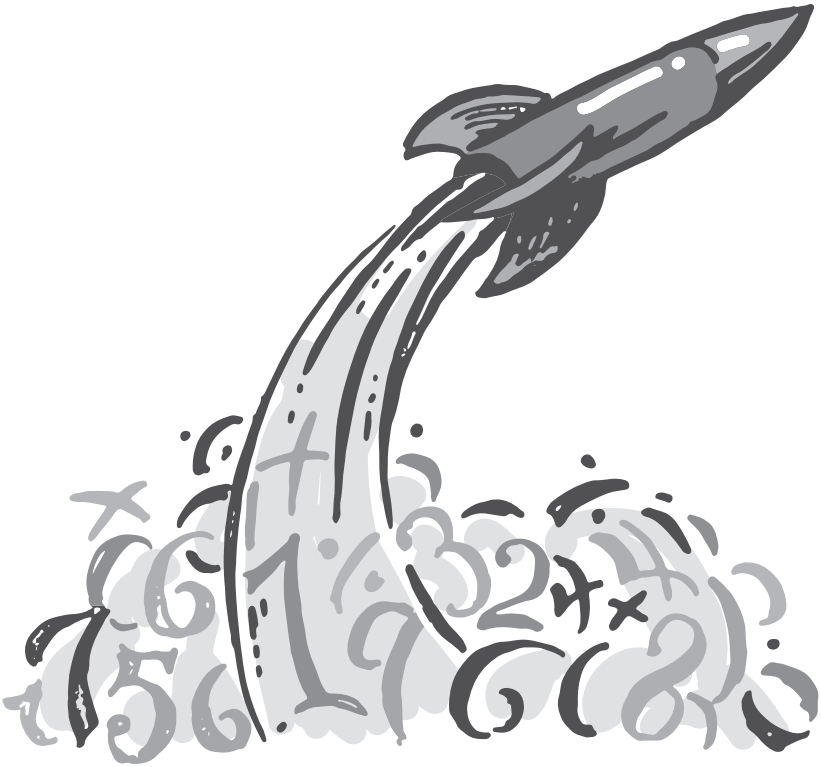

United Way Greater Houston

MATH

In Partnership with ConocoPhillips

MATH-in-a-Flash

Find the missing number:

$100 + $40 + _____ = $149

MATH-in-a-Flash

Efran makes $10.25 an hour. He worked 32 hours this week. How much money did he make?

MATH-in-a-Flash

Rhema got a part-time job detailing cars for the Express Wash company. She earned $150 dollars in wages. Her paycheck was $100 dollars. What was taken from her paycheck?

MATH-in-a-Flash

Janet is purchasing drinks for a party. She bought 4 packs of Dr. Pepper that came with a dozen cans. She purchased 2 packs of Sprite that came in packs of 8 cans, and she purchased 3 packs of Pepsi that came in packages of 6 cans. What is the total number of cans of soda that Janet purchased for the party? *Remember to show your work.*

MATH-in-a-Flash

Challenge: So you think you can Math?

The seven sets of numbers below all have a certain logic that is the same in all seven numbers. See if you can determine the relationship and come up with the final digit of the last number. *Remember to show your work*.

a. 1 3 8 2 1

b. 5 1 3 4 2

c. 6 0 0 2 7

d. 9 2 0 4 0

e. 2 5 1 1 6

f. 4 4 4 0 3

g. 7 0 3 1 ?

So you think you can math?

More Challenge Questions

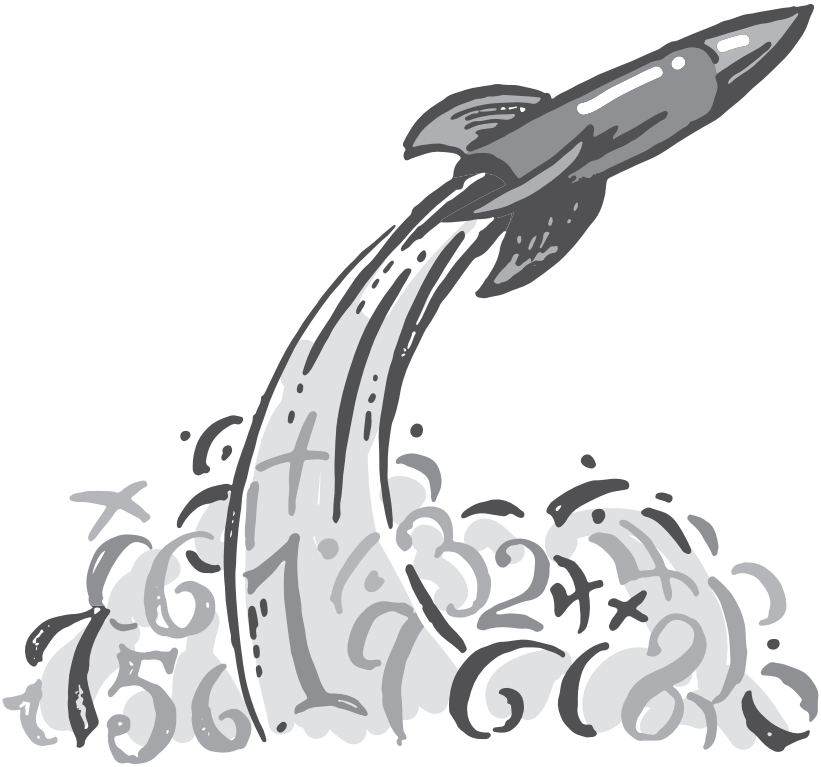

United Way Greater Houston

MATH

In Partnership with ConocoPhillips

MATH-in-a-Flash

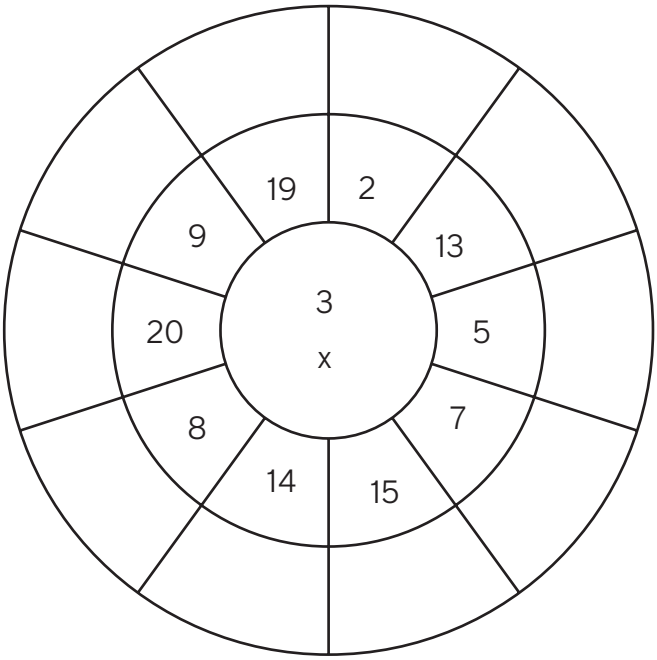

Multiply the following:

MATH-in-a-Flash

Jim rides the bus to and from school each day. A one-way trip is 8.12 kilometers. How many kilometers does he travel in 3 days? *Remember to show your work.*

MATH-in-a-Flash

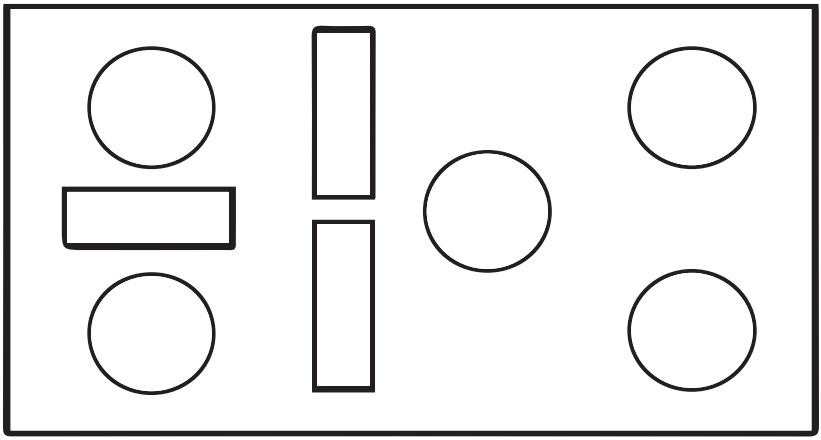

The floor plan below shows how The Venue sets up their main conference room. The circular tables seat 12 guests and the rectangular tables seat 8 people. If after receiving the floor plan, Mary asks them to add on 1 more circular table, how many people can be seated at the circular table? What's the total amount of people in the Venue if all seats are filled?

MATH-in-a-Flash

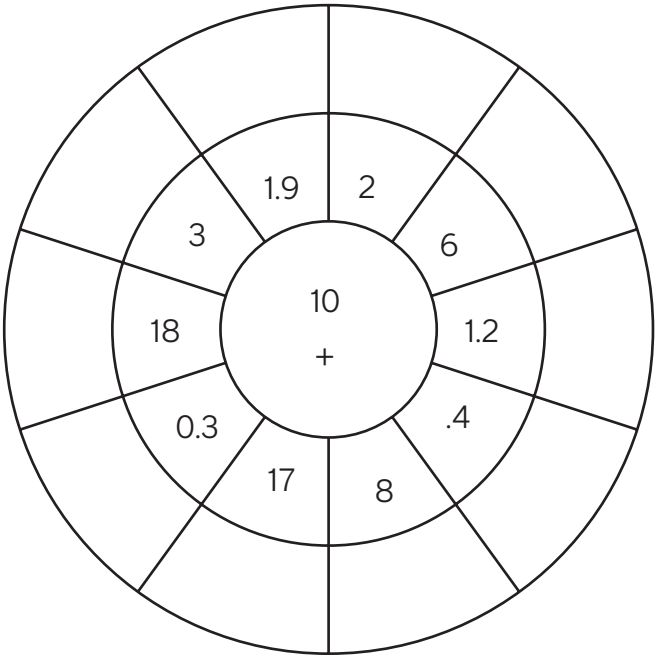

Add the following:

MATH-in-a-Flash

A broken scale is used to measure the height of the plant. The length of the broken scale is 12 cm. The height of the plant is 4.15 times greater than the broken scale. What is the height of the plant? *Remember to show your work*.

MATH-in-a-Flash

Mark uses the computer for 12 hours. If the average power consumption of a computer per hour is 299 watt, how much power does Mark use? *Remember to show your work*.

MATH-in-a-Flash

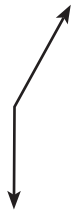

Classify the angle

a. Acute
b. Obtuse
c. Right

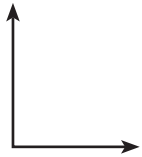

Classify the angle

a. Acute
b. Obtuse
c. Right

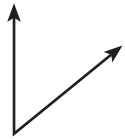

Classify the angle

a. Acute
b. Obtuse
c. Right

MATH-in-a-Flash

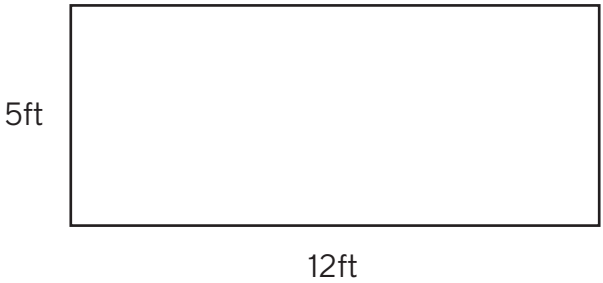

Find the Area. *Remember to show your work.*

MATH-in-a-Flash

Below is a partial magic square using the numbers 1-16. The rows, columns, and diagonals must each total the same sum. Place the final four numbers in the appropriate squares

16	9	2	7
6	?	?	13
11	?	?	4
1	8	15	10

MATH-in-a-Flash

What number does Stem 2 and Leaf 6 represent on the Stem and Leaf plot?

Stem	Leaf
1	2 3 3 5 7 8
2	2 6 6
3	5
4	0

MATH-in-a-Flash

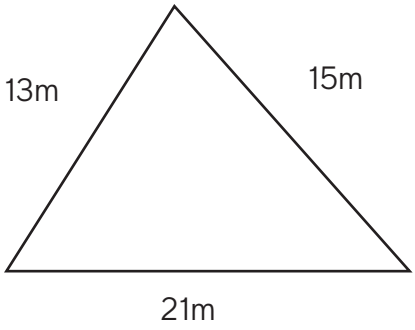

What is the perimeter of the triangle? *Remember to show your work.*

MATH-in-a-Flash

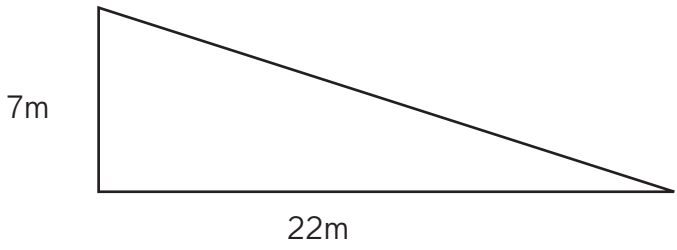

Find the area of the triangle: *Remember to show your work*.

MATH-in-a-Flash

Determine the equivalent fraction: *Remember to show your work.*

$\frac{1}{2} =$

a. $\frac{3}{6}$

b. $\frac{3}{4}$

c. $\frac{2}{6}$

Comparing fractions: *Remember to show your work.*

Is $\frac{3}{8} <$ or $> \frac{5}{12}$

MATH-in-a-Flash

Subtract the fraction and simplify if needed: *Remember to show your work.*

$\frac{7}{6} - \frac{5}{6} =$

Add the fraction: *Remember to show your work.*

$\frac{3}{10} + \frac{4}{10} =$

Add the fraction: *Remember to show your work.*

$\frac{1}{3} + \frac{3}{8} =$

MATH-in-a-Flash

Write the following decimal as a fraction.

0.27 =

MATH-in-a-Flash

Write the following decimal as a fraction.

0.5 =

MATH-in-a-Flash

There are 14,240 books in a library. They are arranged on shelves that hold 8 books each. How many shelves are in the library? *Remember to show your work*.

MATH-in-a-Flash

Find the missing number.

800 + 50 + _____+ 1 = 7851

MATH-in-a-Flash

Place Value: Fill the numbers in the Place Value

Number	Thousands	Hundreds	Tens	Ones
342				
68				
7951				

MATH-in-a-Flash

Convert.

23 ft 7 in = _____ in

MATH-in-a-Flash

Find the secret trail. Start from the circled number in the box. Using the operation provided at the bottom of the box, add or subtract the numbers to create a trail to the end of the circled number.

9	2	4	2
START 4	5	5	5
5	6	6	5
4	10	8	7
		+	49

END

5	7	8	1
9	1	10	3
5	1	6	9
START 30	10	5	2
		-	1

END

MATH-in-a-Flash

Find the secret trail.

START

50	9	2	4
7	4	2	5
10	9	1	6
3	3	10	7
		-	10

END

Solve:

5	-	2	+	10	=	
-		+		-		+
2	+	6	-	3	=	
+		-		+		+
5	-	2	+	8	=	
=		=		=		=
	+		+		=	

Resources

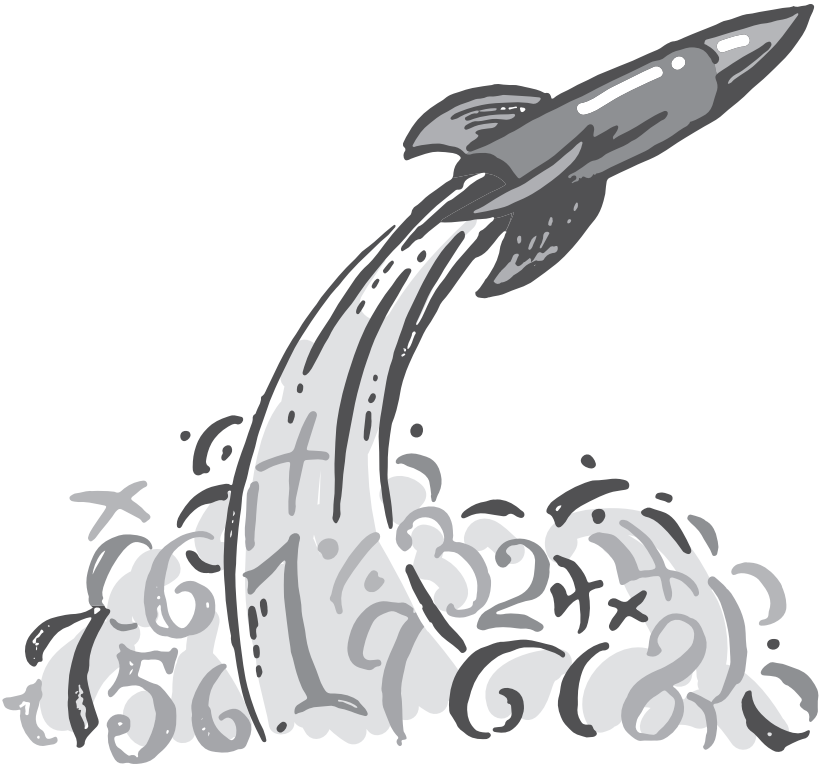

United Way Greater Houston

MATH

In Partnership with ConocoPhillips

MATH-in-a-Flash

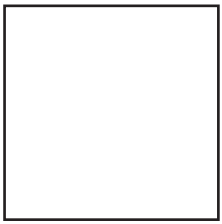

Perimeter of a square: 4a

Area of a square: $A = a^2$

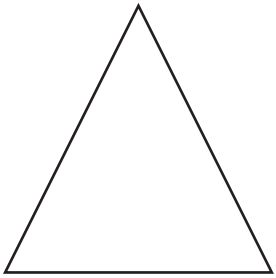

Perimeter of a triangle: a + b + c

Area of a Triangle: $A = \frac{1}{2} bh$

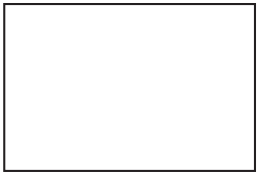

Perimeter of a rectangle: 2l + 2w

Area of a rectangle: l • W

Obtuse Angle= Greater than 90 degrees

Acute Angle= Less than 90 degrees

Right Angle= 90 degrees

MATH-in-a-Flash

Problem Solving Strategies

1. Read the Problem.
2. Circle the numbers.
3. Underline the facts (key words) you need to solve the problem.
4. Draw a picture if needed to help you solve the problem.
5. Solve the problem and show your work.

Distance Conversion

12 inches = 1 foot

Order of Operations:

Parenthesis ( )

Exponent Exponent

Multiply (x)

Divide (÷)

Add (+)

Subtract (-)

Less Than <

Greater Than >